とけいを　よみましょう(5)-1

なまえ

じかんをみて、ながいはりを かきましょう。

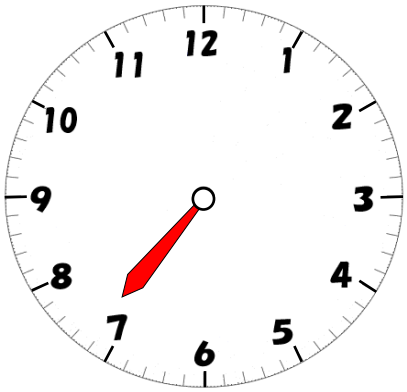

7じ　15ふん

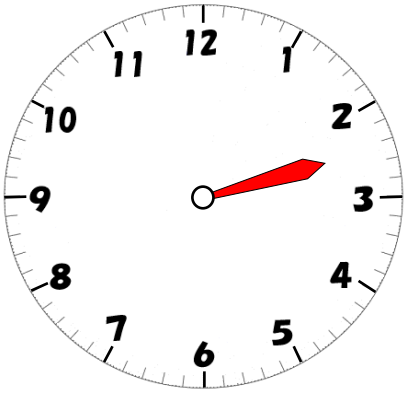

2じ　40ふん

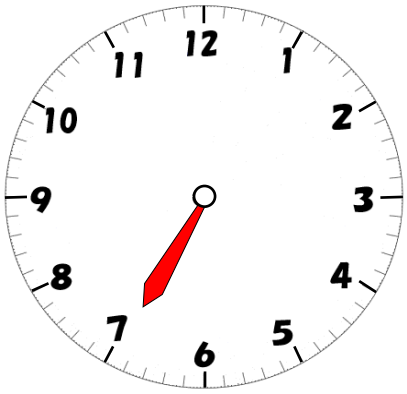

6じ　50ふん

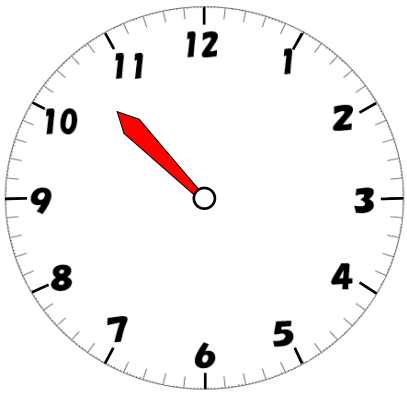

10じ　25ふん

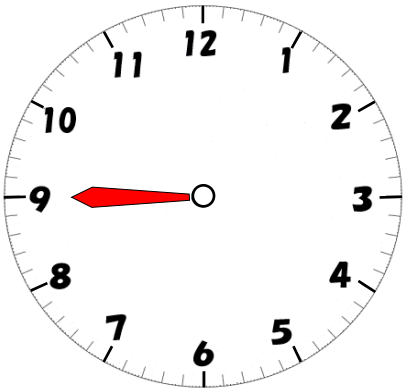

9じ　5ふん

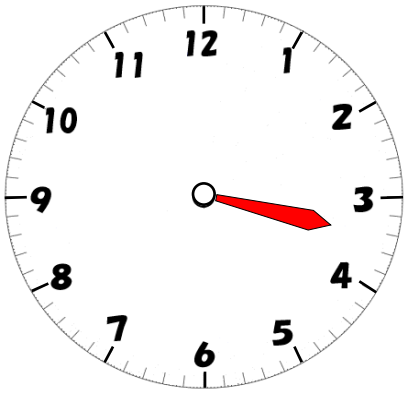

3じ　30ふん